Welk cijfer probeert de plant te verstoppen?

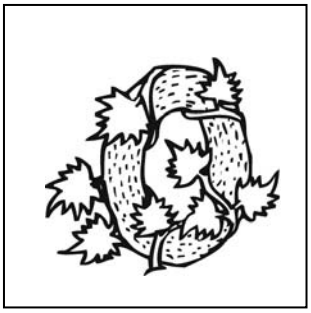

1 0 2 9

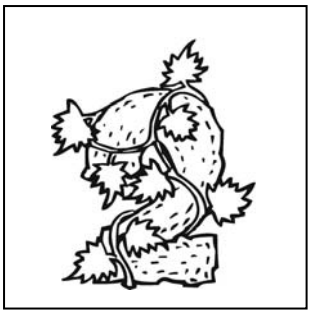

0 7 2 8

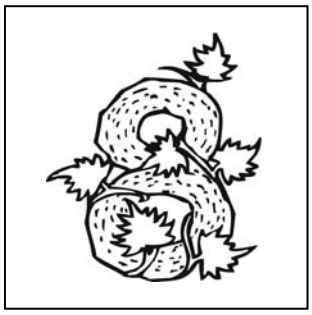

9 3 6 8

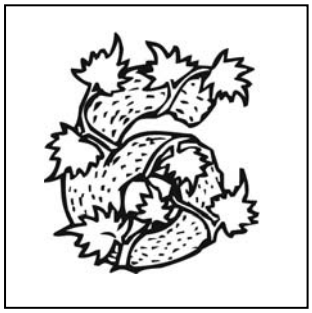

6 9 0 4

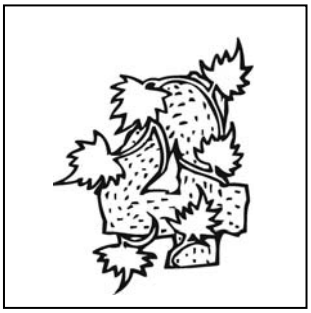

7 3 4 6

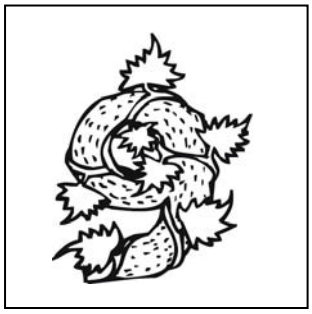

6 9 3 0

© www.jufsanne.com