Welk cijfer probeert de olifant te verstoppen?

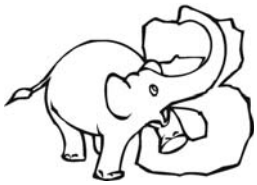

1 4 2 3

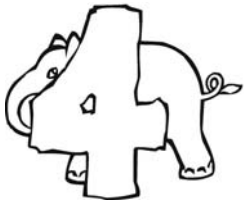

0 7 4 8

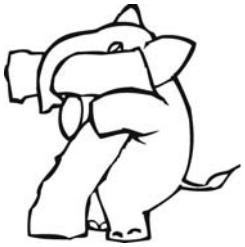

2 7 5 1

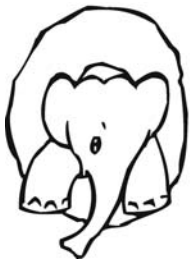

8 2 6 0

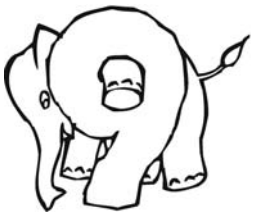

9 0 8 6

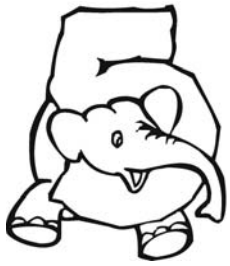

7 5 3 2

© www.jufsanne.com